Name _____

Share and Show

Math Board

Write a rule for the sequence.

1. 0.5, 1.8, 3.1, 4.4, …

Think: Is the sequence increasing or decreasing?

Rule: _____

2. 23.2, 22.1, 21, 19.9, …

Rule: _____

Write a rule for the pattern using an expression. Then use the rule to find the unknown term.

3. 0.3, 1.5, _____, 3.9, 5.1

Rule: _____

4. 19.5, 18.8, 18.1, 17.4, _____

Rule: _____

Math Talk

MTR 2.1 Demonstrate understanding in multiple ways.

Besides addition, what other operation can be used to describe an increase from one term to the next?

On Your Own

Write the first four terms of the sequence.

5. **Rule:** start at 10.64, subtract 1.45

_____, _____, _____, _____

6. **Rule:** start at 0.87, add 2.15

_____, _____, _____, _____

7. **Rule:** start at 19.3, add 1.8

_____, _____, _____, _____

8. **Rule:** start at 29.7, subtract 0.4

_____, _____, _____, _____

9.

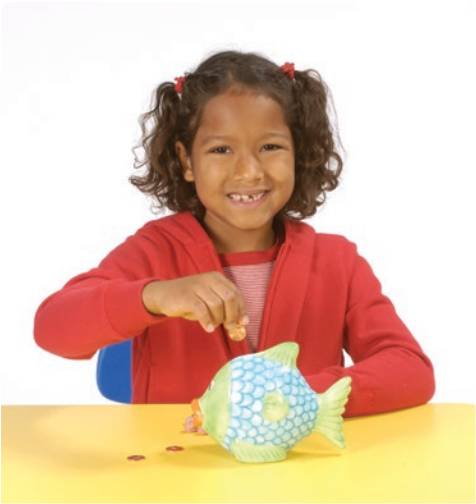

Marta put $4.87 in her coin bank. Each day she added 1 quarter, 1 nickel, and 3 pennies. How much money was in her coin bank after 6 days? Write the rule for the pattern as an expression.

_____

_____

10. **MTR** Look at the list below. Do the numbers show a pattern? Explain how you know.

11.23, 10.75, 10.3, 9.82, 9.37, 8.89

_____

_____

© Houghton Mifflin Harcourt Publishing Company • Image Credits: ©HMH

Problem Solving · Applications Real World

11. Bren has a deck of cards. As shown below, each card is labeled with a rule describing a pattern in a sequence. Select a card and decide on a starting number. Use the rule to write the first five terms in your sequence.

MATH on the Spot

Add 1.6	Add 0.33	Add 6.5	Add 0.25	Add 1.15

Sequence: _____ , _____ , _____ , _____ , _____

Write a problem that relates to your sequence and requires the sequence be extended to solve.

Pose a Problem

_____

_____

_____

_____

_____

_____

_____

_____

_____

Solve your problem.

12. Jin-hye and Huy are playing a number pattern game. Huy wrote the following sequence.

33.5, 34.6, 35.7, _____, 37.9

What is the unknown term in the sequence? _____

© Houghton Mifflin Harcourt Publishing Company